Morning Year One! ☺

As always, it is not necessary to print out all of these slides so please read them through carefully so you can decide exactly which are needed as a paper copy.

Thank you.

Session 2

How Many?

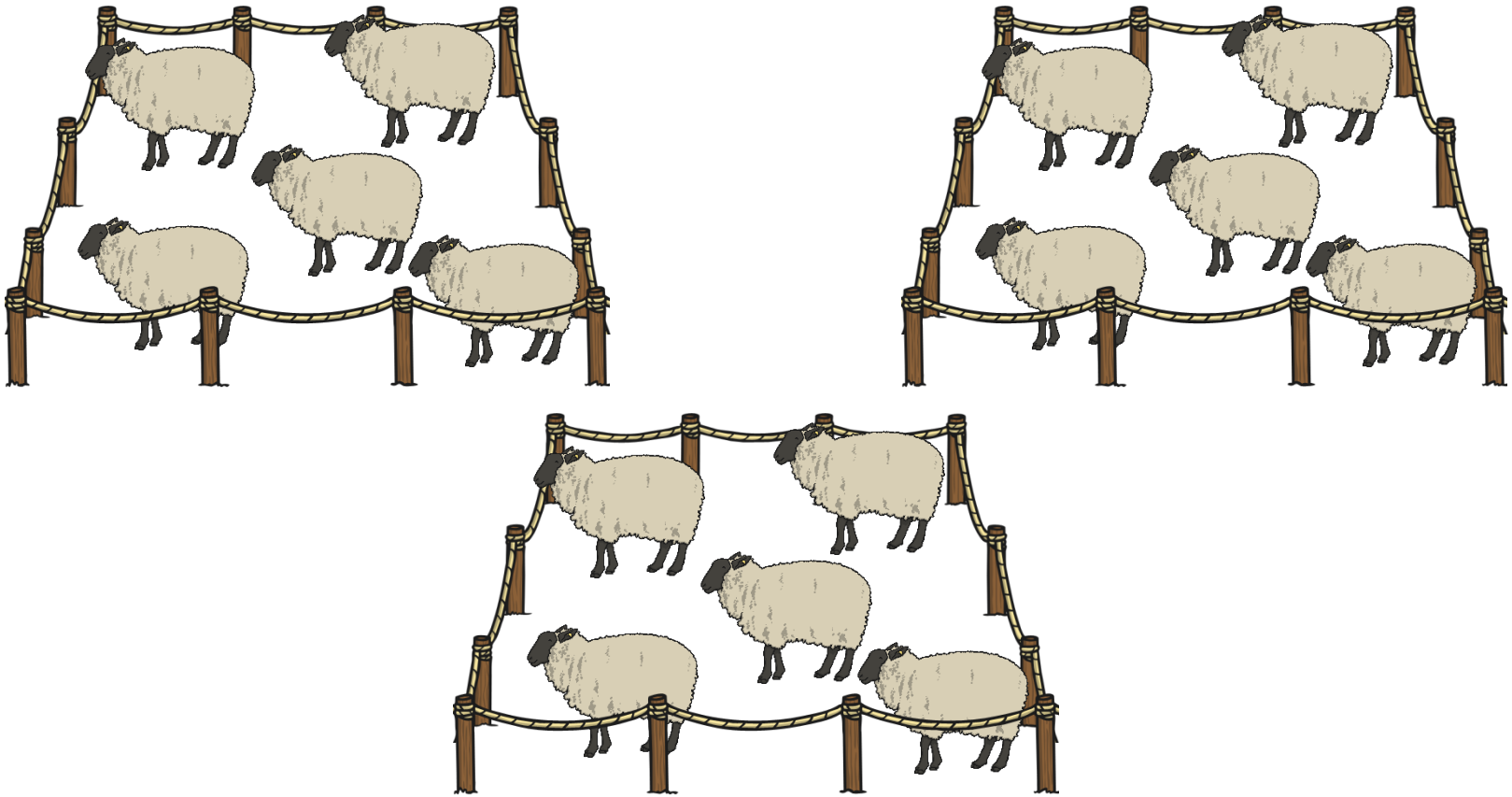

There are five sheep in each pen. How many sheep are there altogether?

How Many?

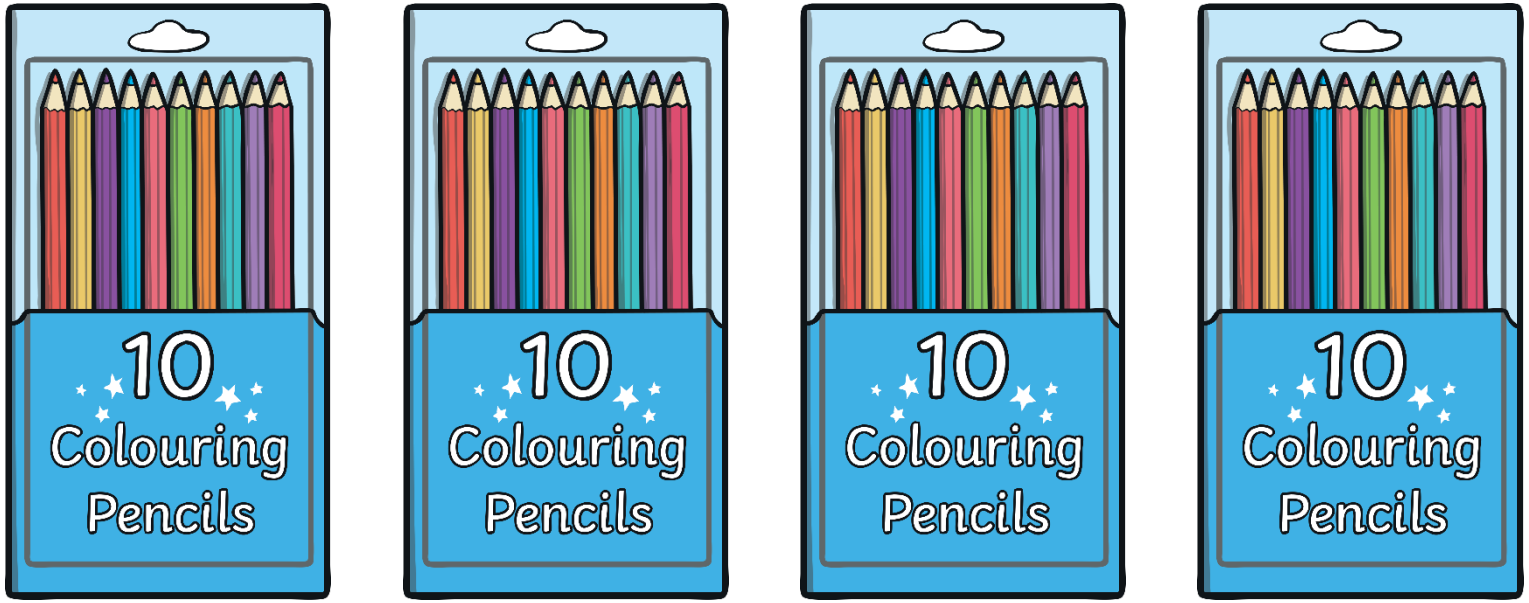

There are ten pencils in each pack. How many pencils are there altogether?

WALT: Recognise the place value of digits within numbers.

*Look at the numbers on the following slides..

*Identify the tens and ones digits.

*Can you write down the tens and ones as a number sentence? I have done this first one for you.

Can you put these numbers into tens and ones?

30

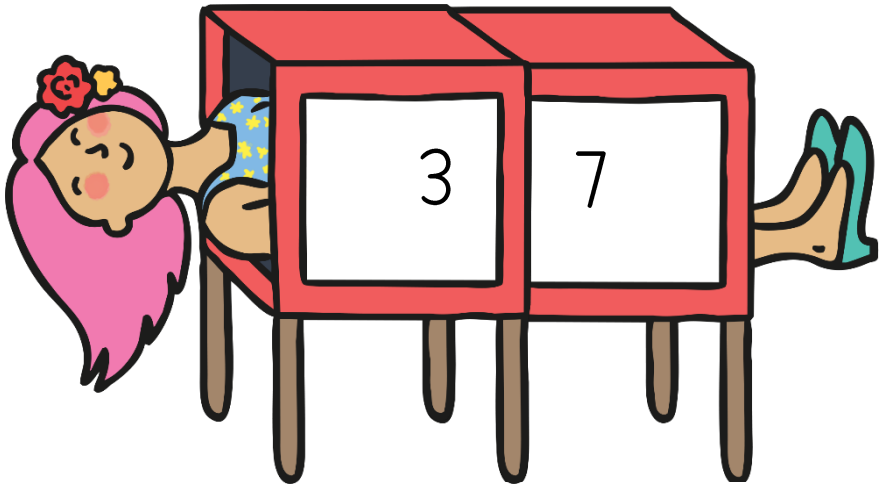

7

30 + 7 = 37

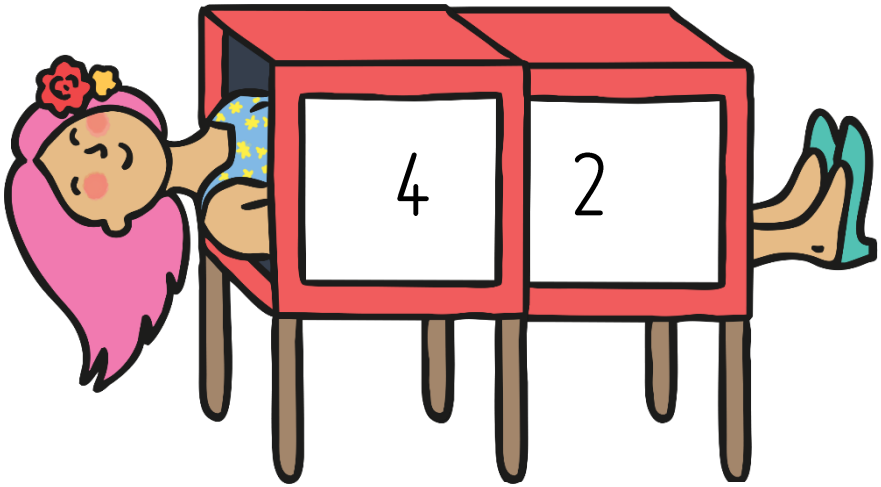

Can you put these numbers into tens and ones?

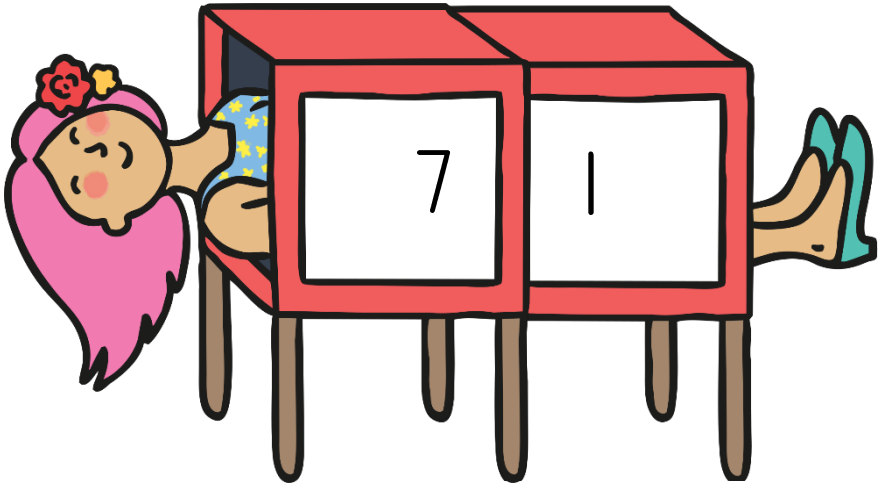

Can you put these numbers into tens and ones?

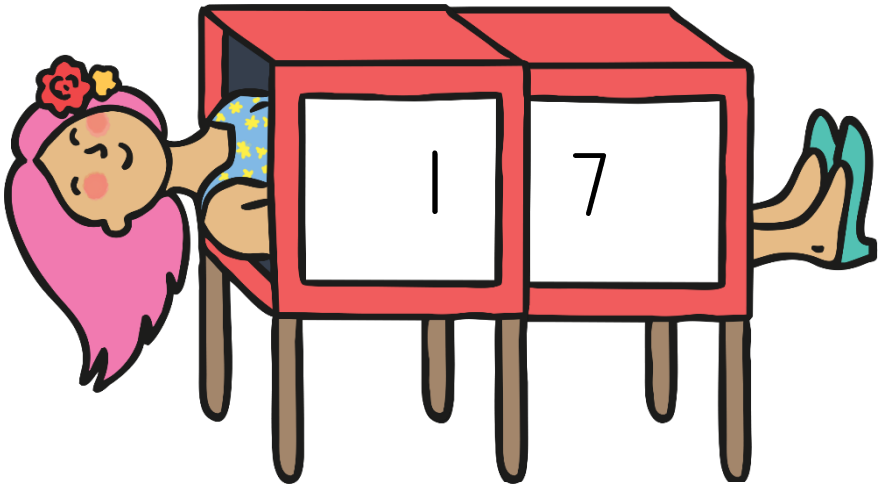

Can you put these numbers into tens and ones?

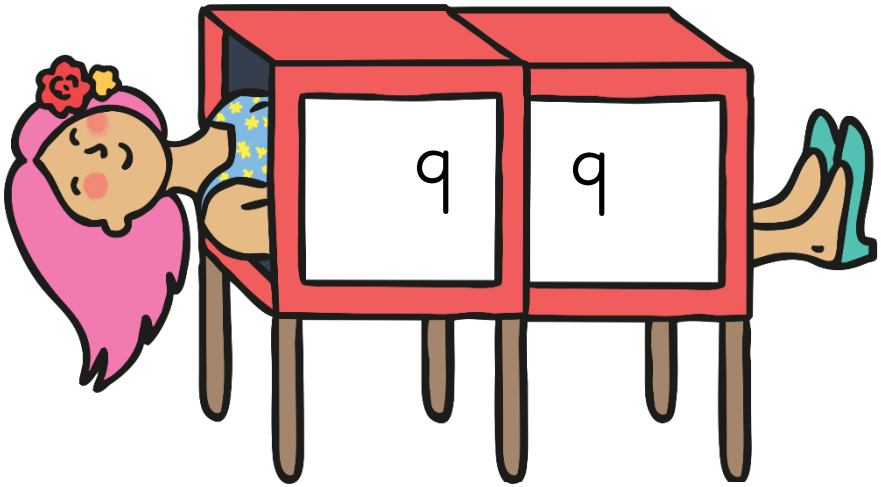

Can you put these numbers into tens and ones?

WALT: Recognise the place value of digits within numbers.

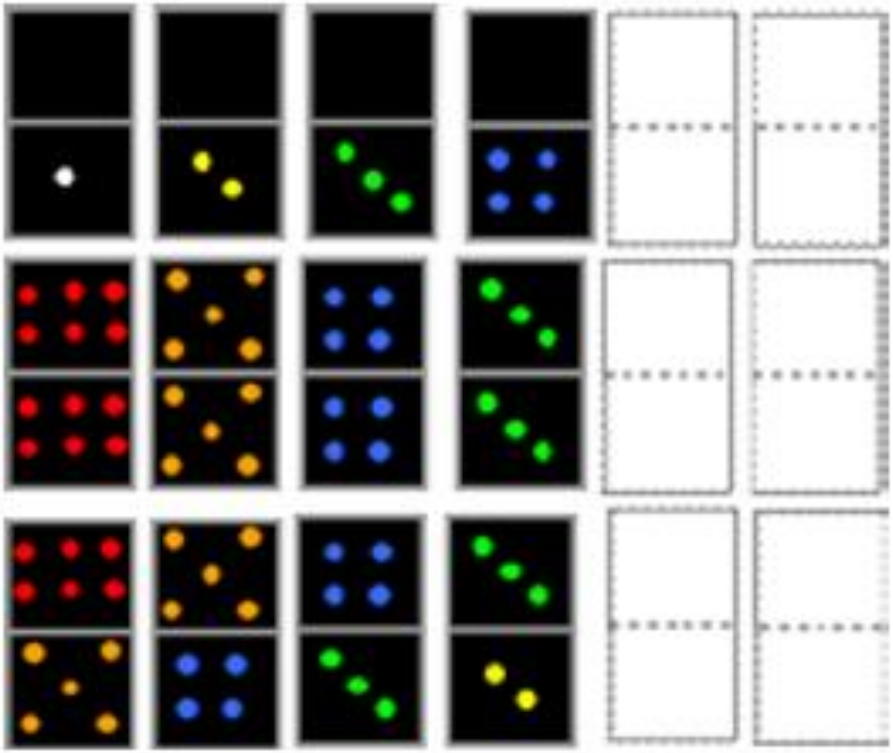

What number comes next in each set of dominoes?

Complete the blank dominoes.

Plenary: Which Numbers?

Which numbers are missing in this sequence?

	13		15	

Which Numbers?

Which numbers are missing in this sequence?

78			81	82